Name _____

Greater Than Less Than

Directions: Compare each set of numbers. Write the correct symbol Greater than (>) or Smaller than (<).

9	☐	8	1	☐	0
0	☐	2	10	☐	2
7	☐	5	6	☐	8
3	☐	7	4	☐	9
4	☐	2	7	☐	10
5	☐	3	9	☐	5

Name _____

Missing Numbers

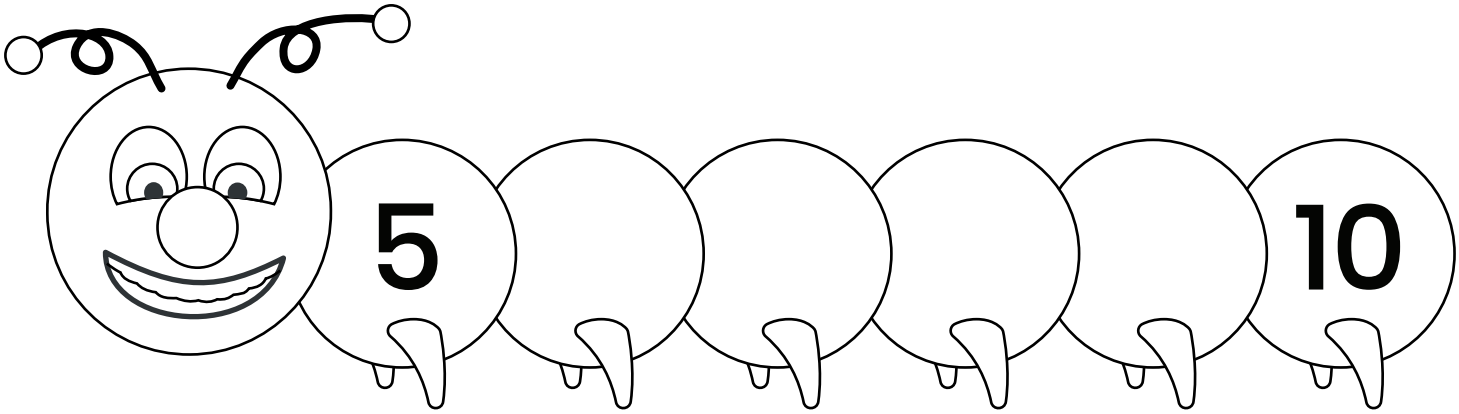

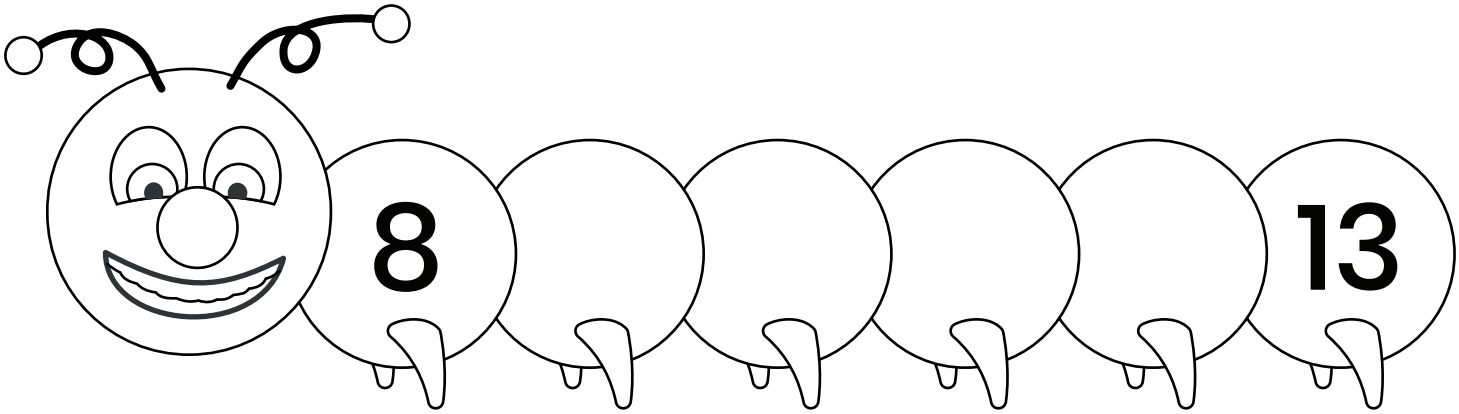

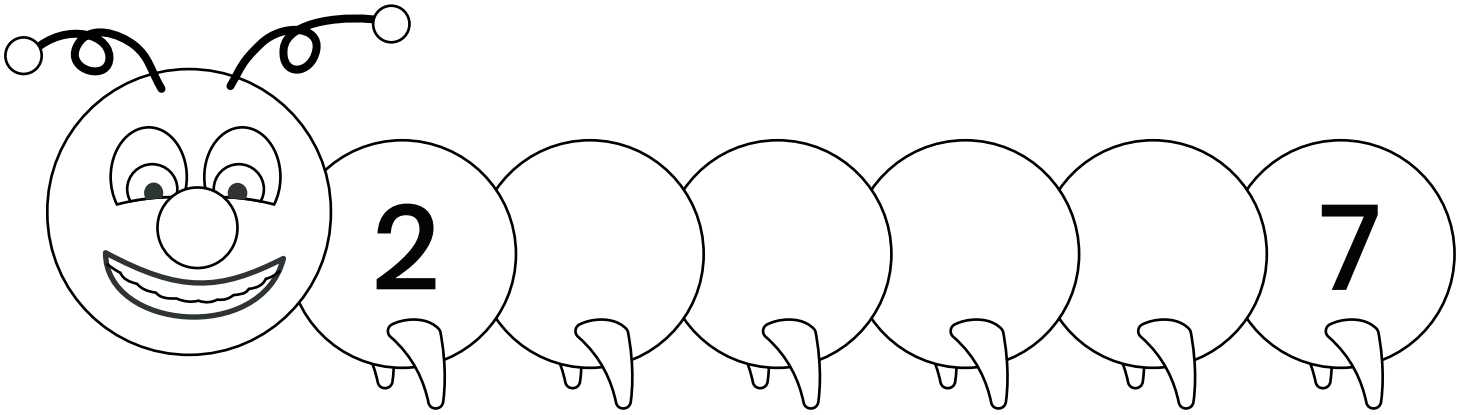

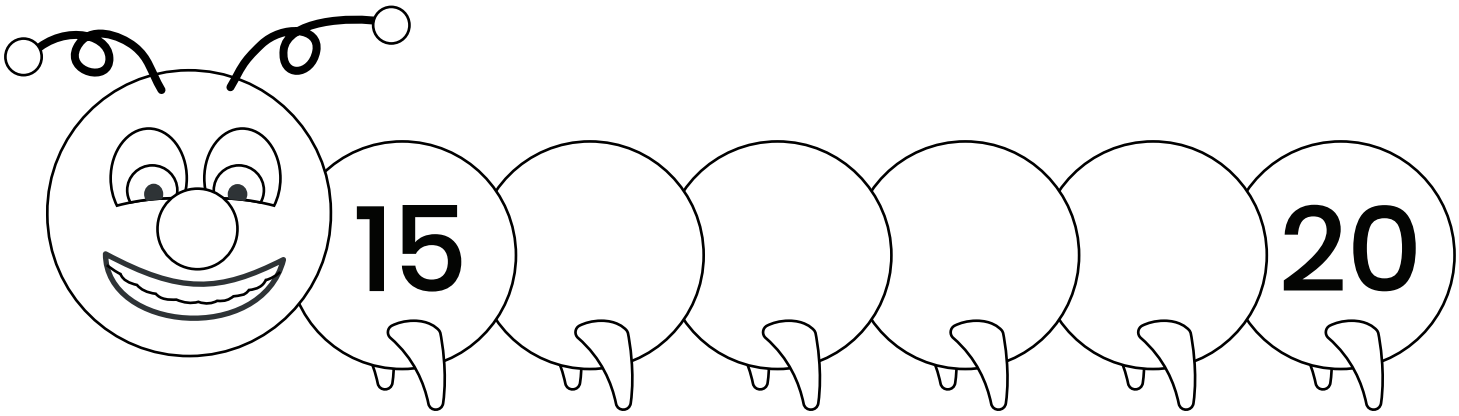

Directions: Write the missing numbers on each caterpillar.

Name _____

Before and After Numbers

Directions: Write the numbers before and after.

	5
	7
	9
	17
	8
	12

15	
9	
3	
13	
6	
1	

Name _____

Count The Stars

Directions: Count the stars. Draw a line to the matching number.

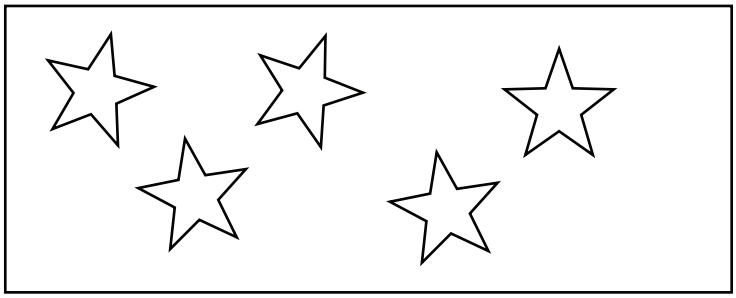

8

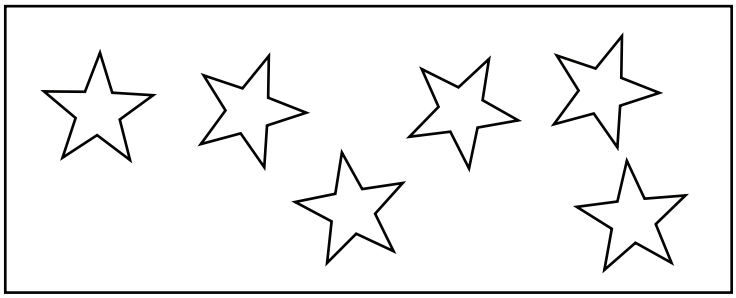

3

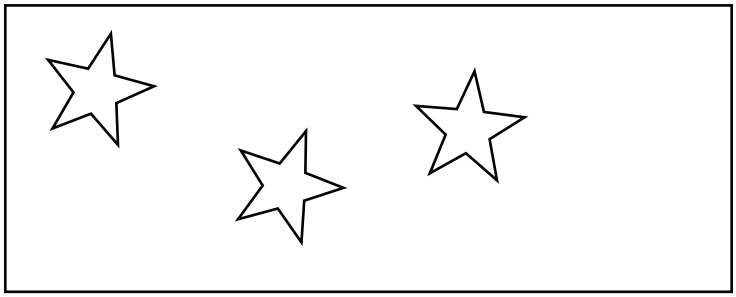

6

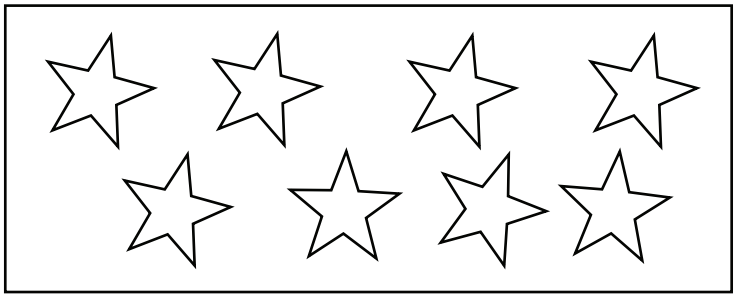

9

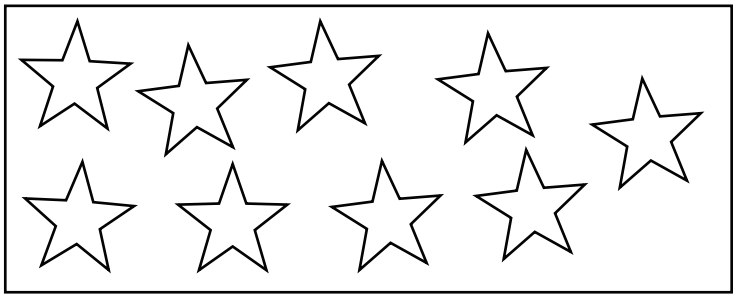

5

Name _____

Shape Patterns

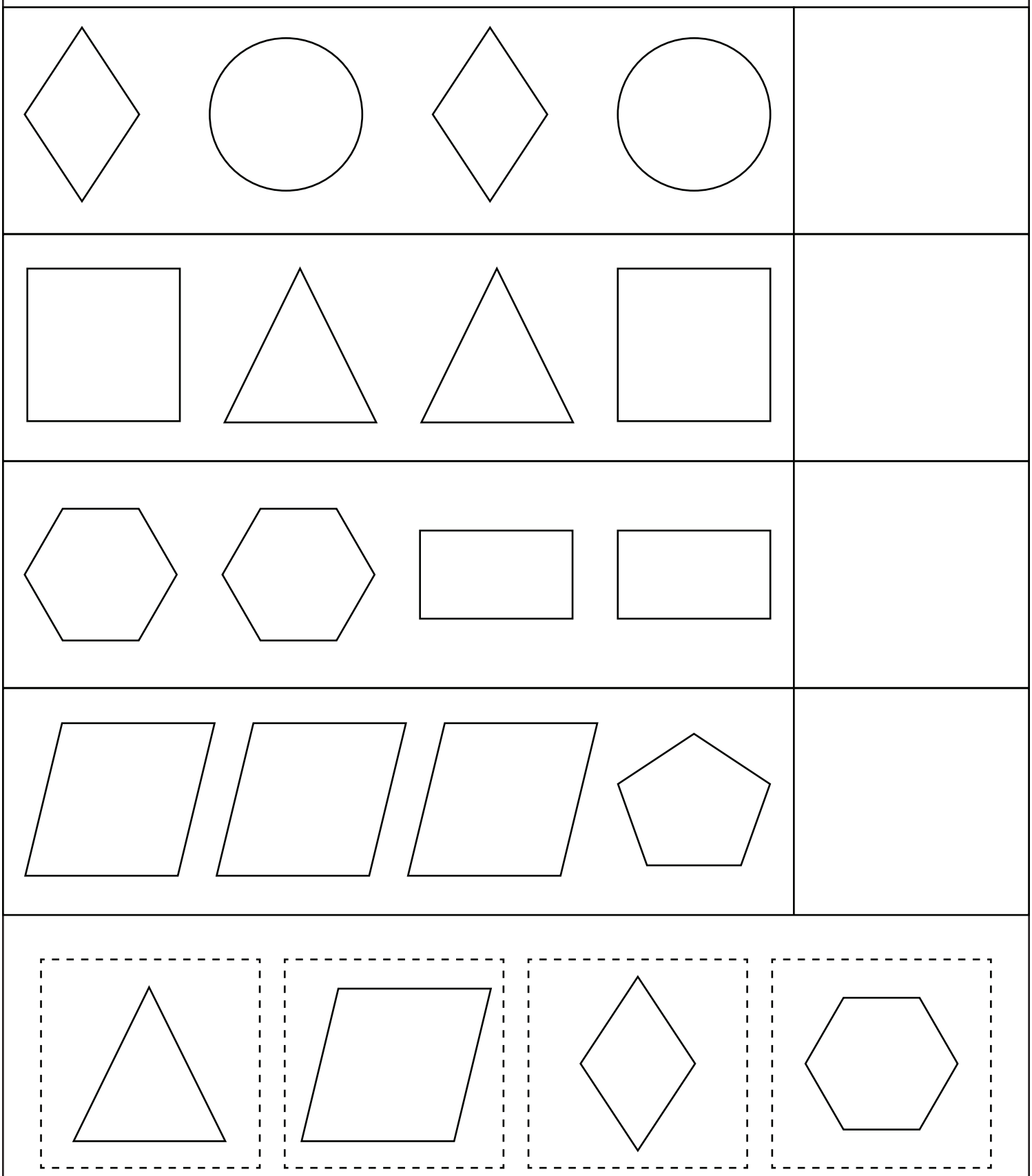

Directions: Cut and paste the shape to complet the pattern.