Name _____

Ice Cream Subtraction

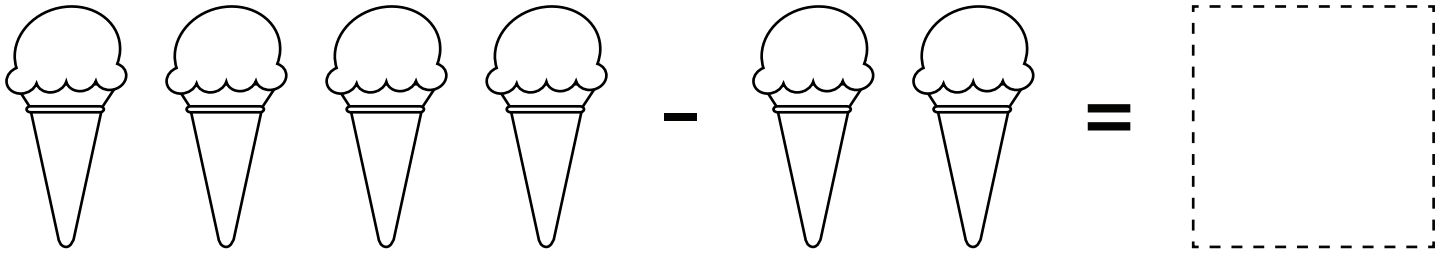

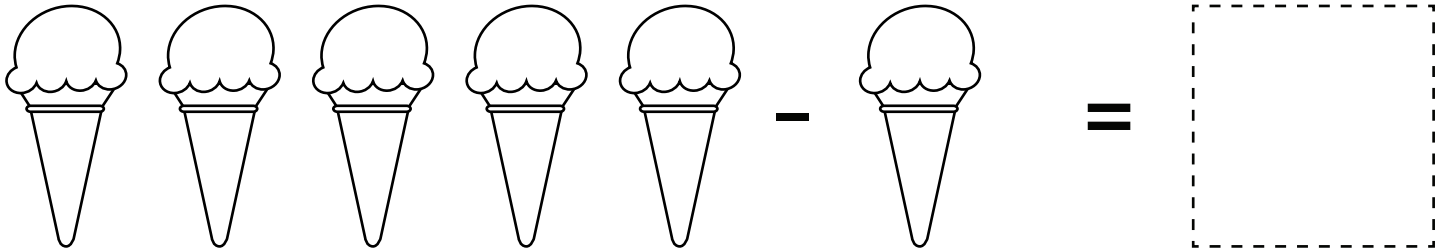

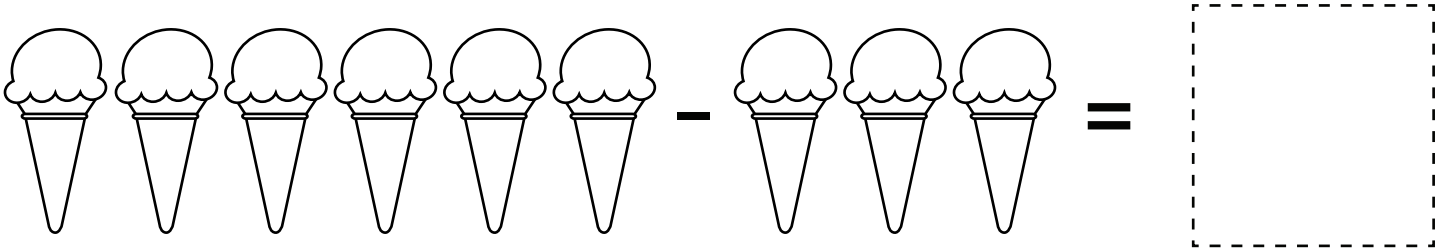

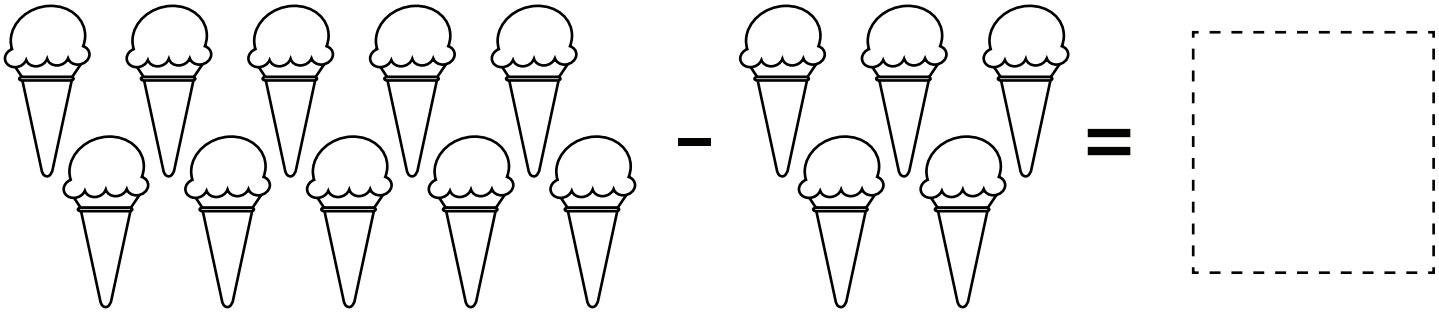

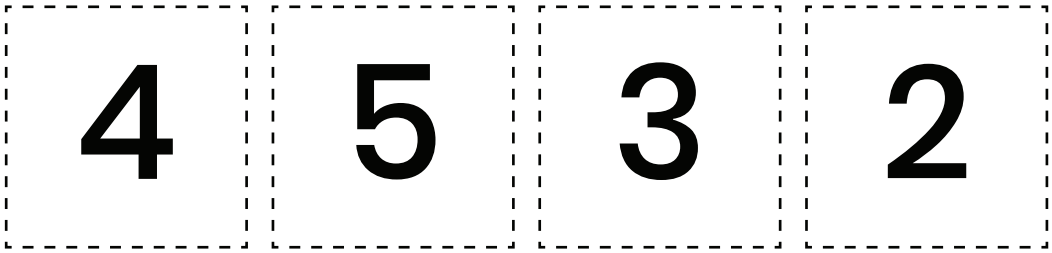

Directions: Cut and paste the correct number to solve the subtraction problems.

Name _____

Summer Dessert Subtraction

Directions: Look at the pictures and write the correct equation.

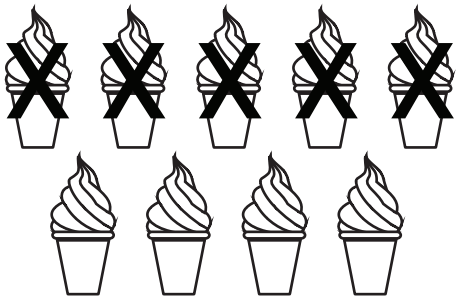

☐ - ☐ = ☐

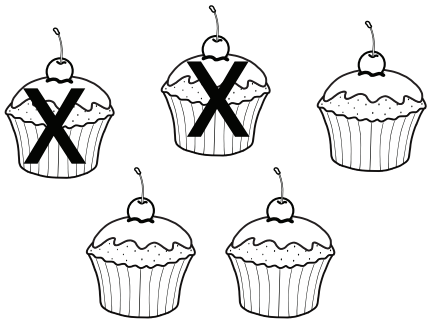

☐ - ☐ = ☐

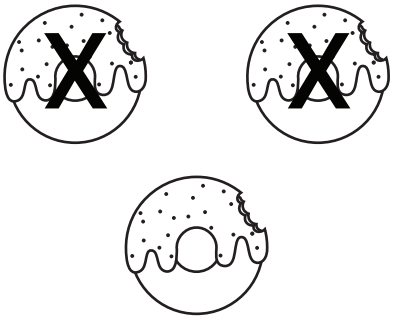

☐ - ☐ = ☐

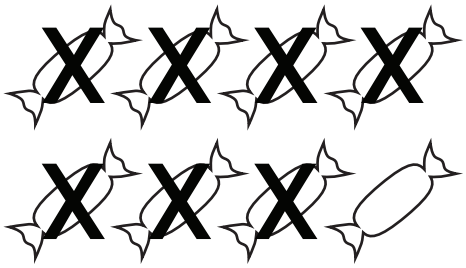

☐ - ☐ = ☐

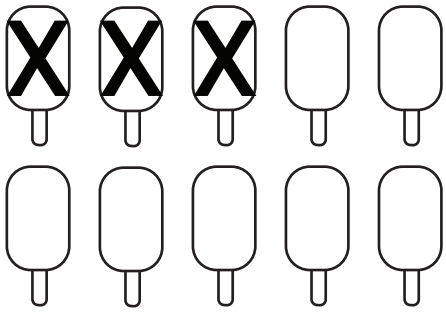

☐ - ☐ = ☐

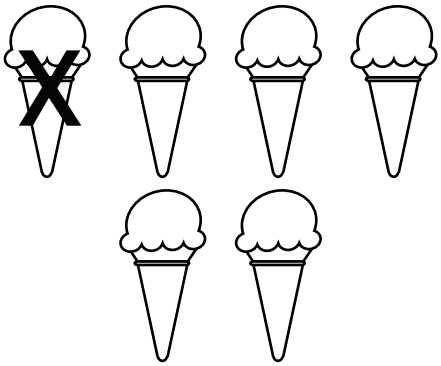

☐ - ☐ = ☐

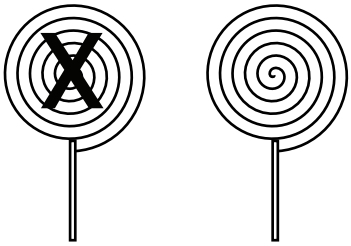

☐ - ☐ = ☐

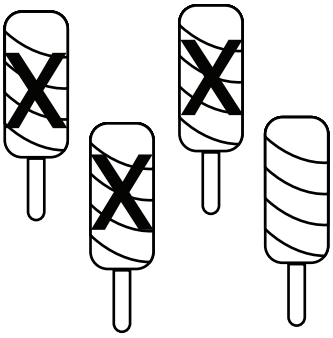

☐ - ☐ = ☐

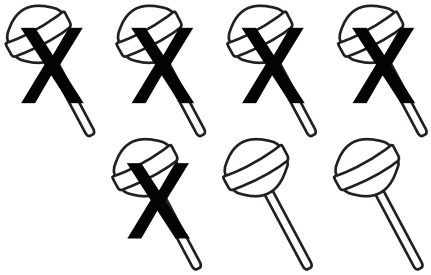

☐ - ☐ = ☐

Name _____

Summer Subtraction

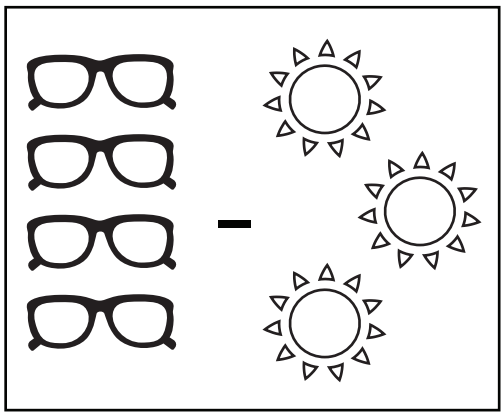

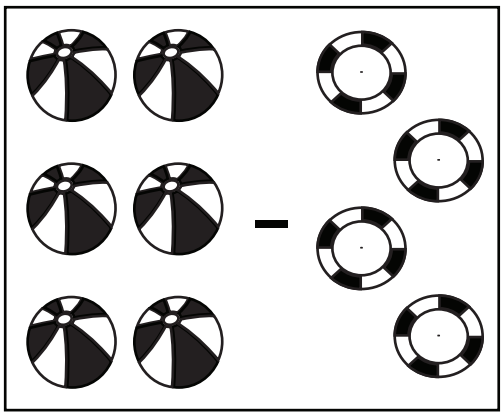

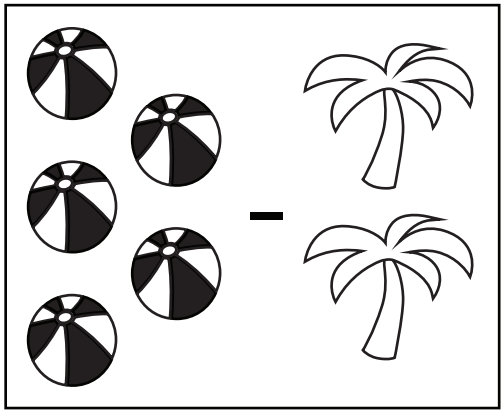

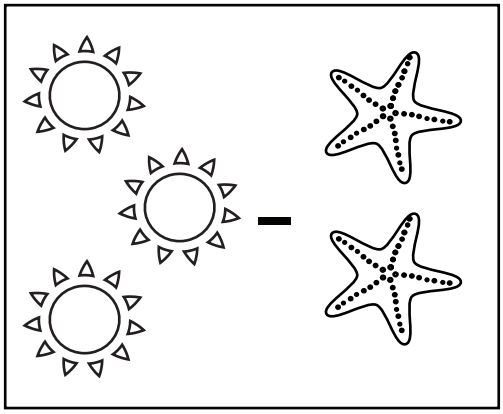

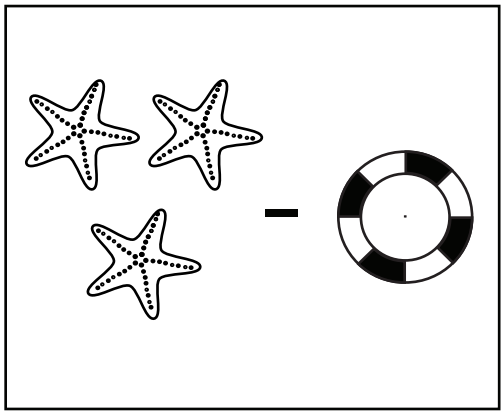

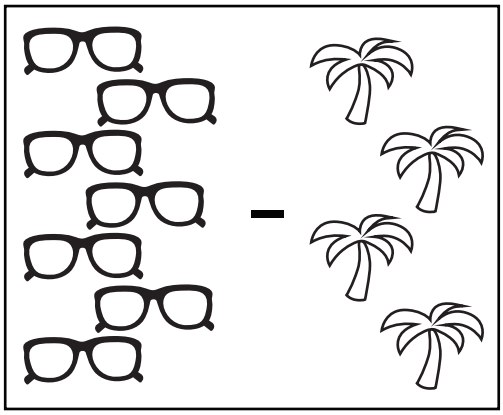

Directions: Connect the same subtractions with a line.