Name _____

Snowman Addition

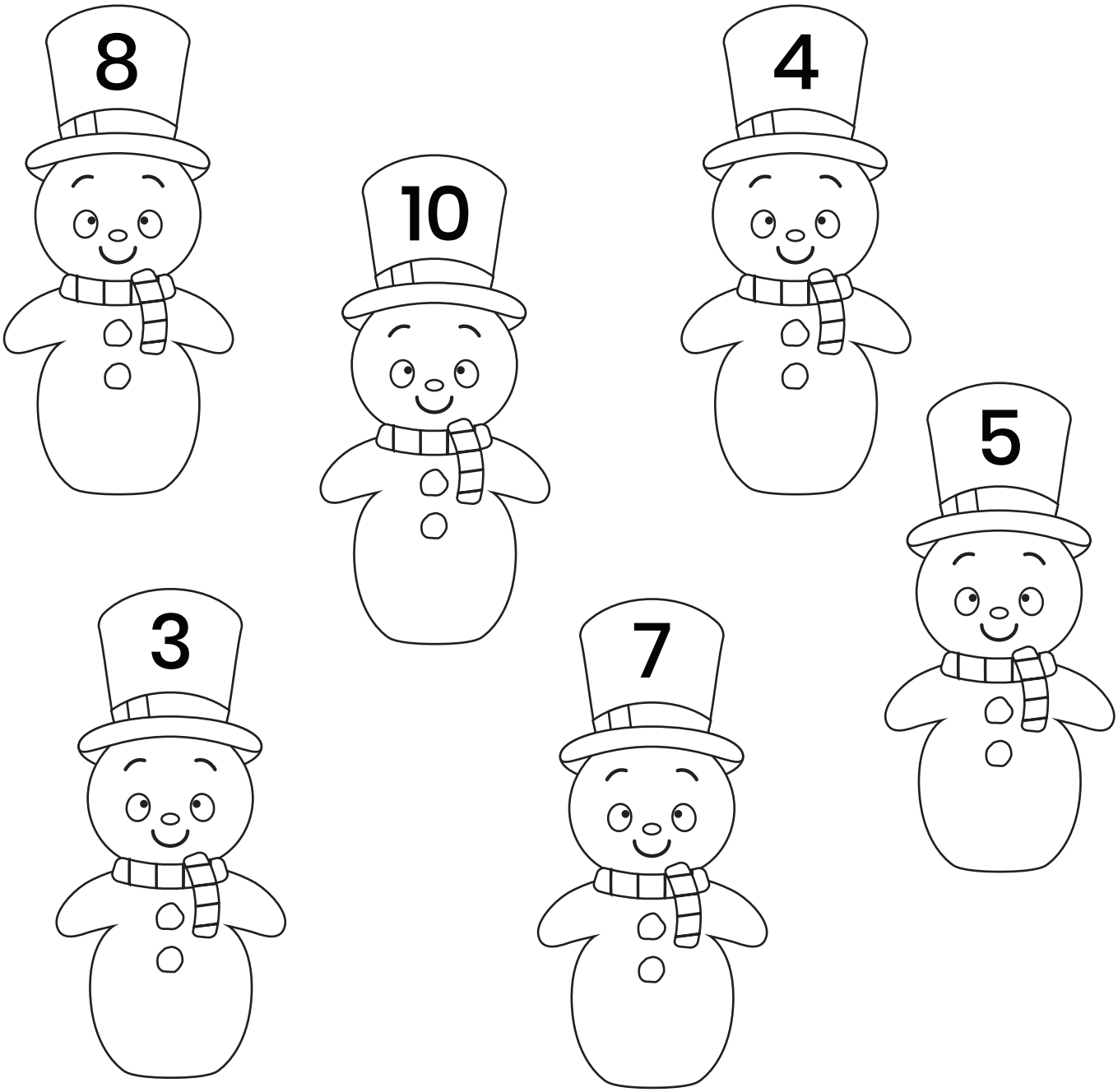

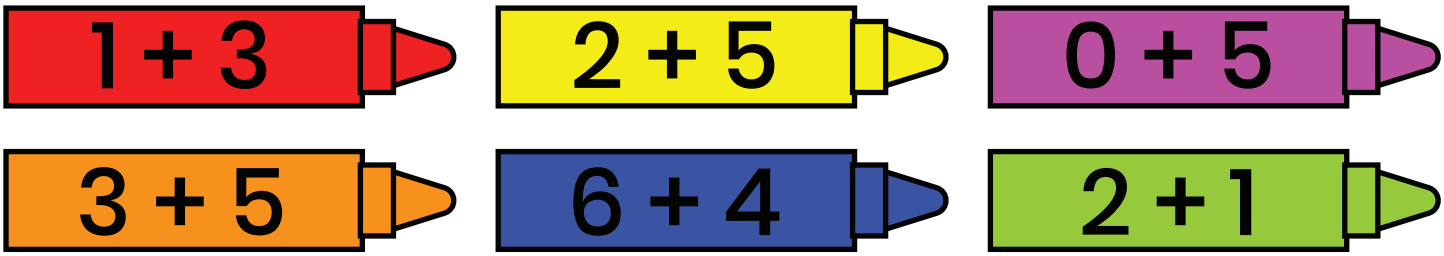

Directions: Solve the addition and color the snowman hat according to the answer.

Name _____

Winter Ten Frame

Directions: Complete the ten frames to make it 10. Write the equation.

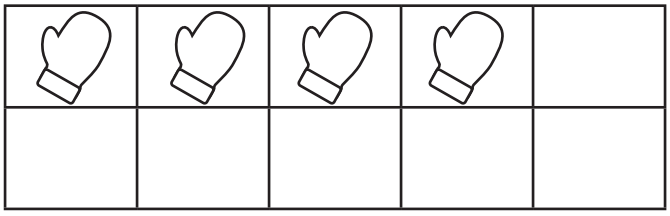

☐ + ☐ = 10

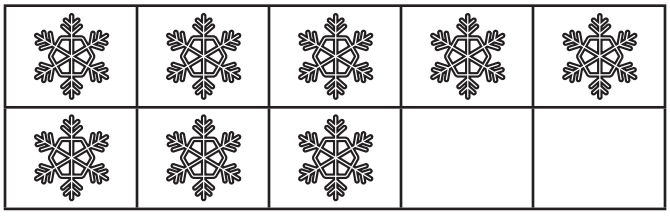

☐ + ☐ = 10

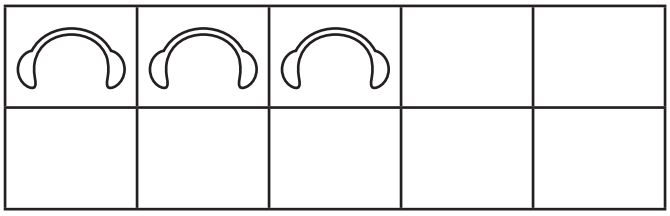

☐ + ☐ = 10

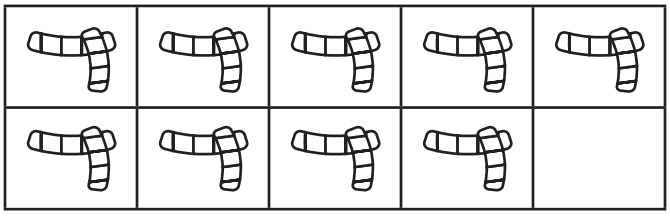

☐ + ☐ = 10

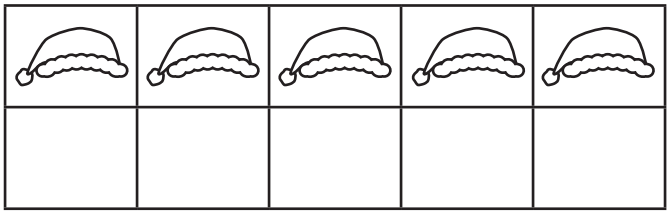

☐ + ☐ = 10

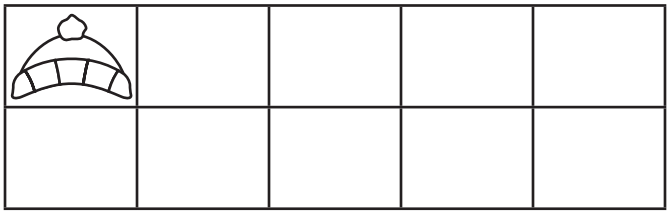

☐ + ☐ = 10

Name _____

Mittens Addition

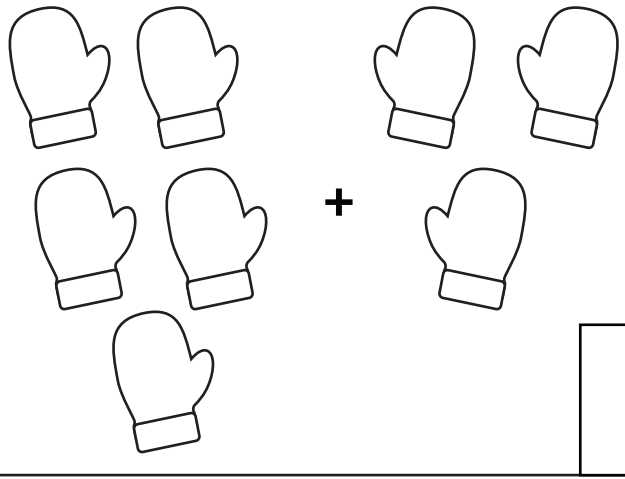

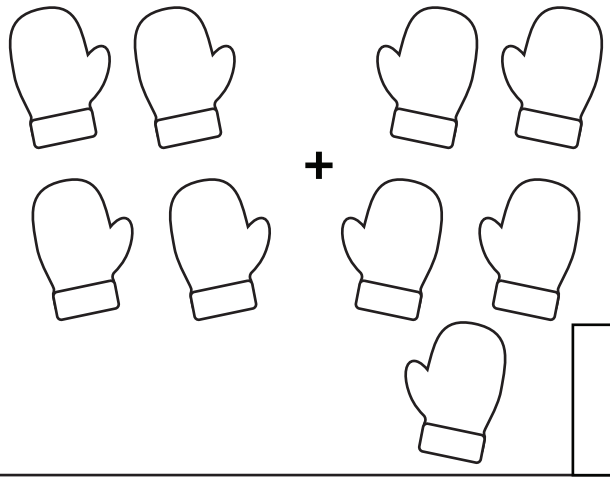

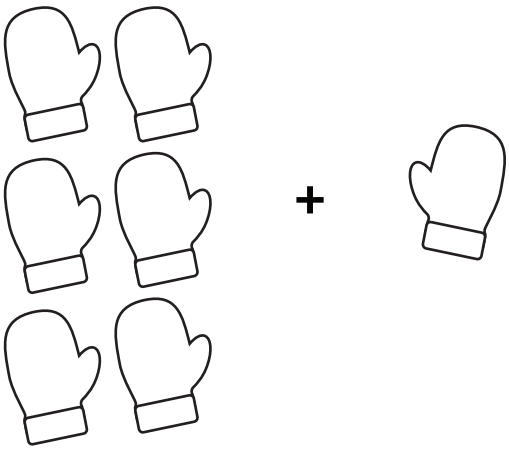

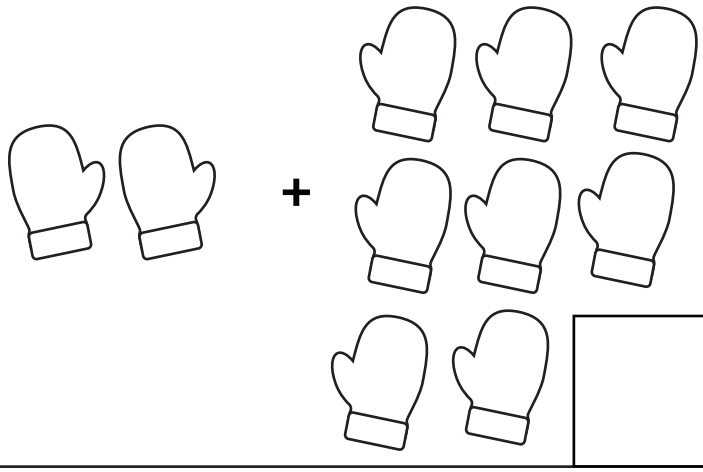

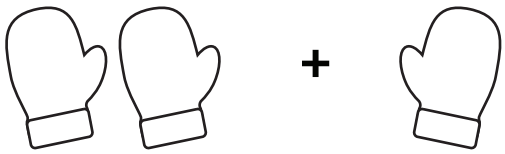

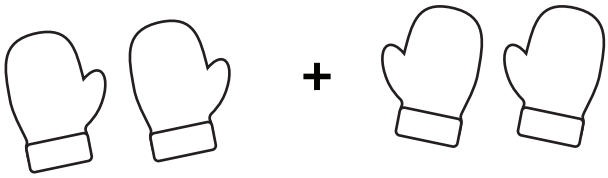

Directions: Cut and paste the correct number to solve the addition.

4	3	7	10	9	8